PRACTICE SHEET - 20

Org by – ABACUS ACADEMY , KALNA

SENIOR Level

Name : _____

Centre Name : _____

TIME = 5 MIN

FULL MARKS = 50

DRAW THE BEADS :

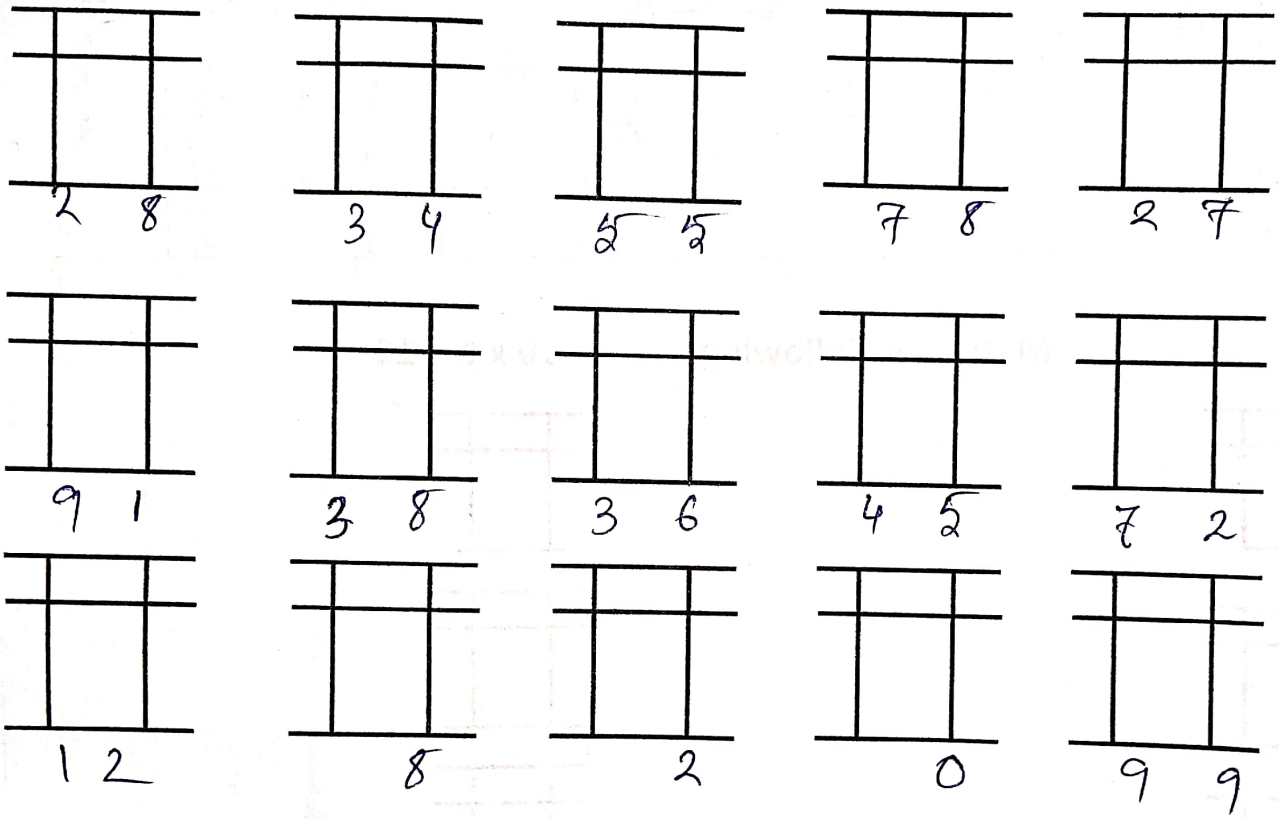

15 X 1 = 15

WRITE THE VALUE OF THE BEADS :

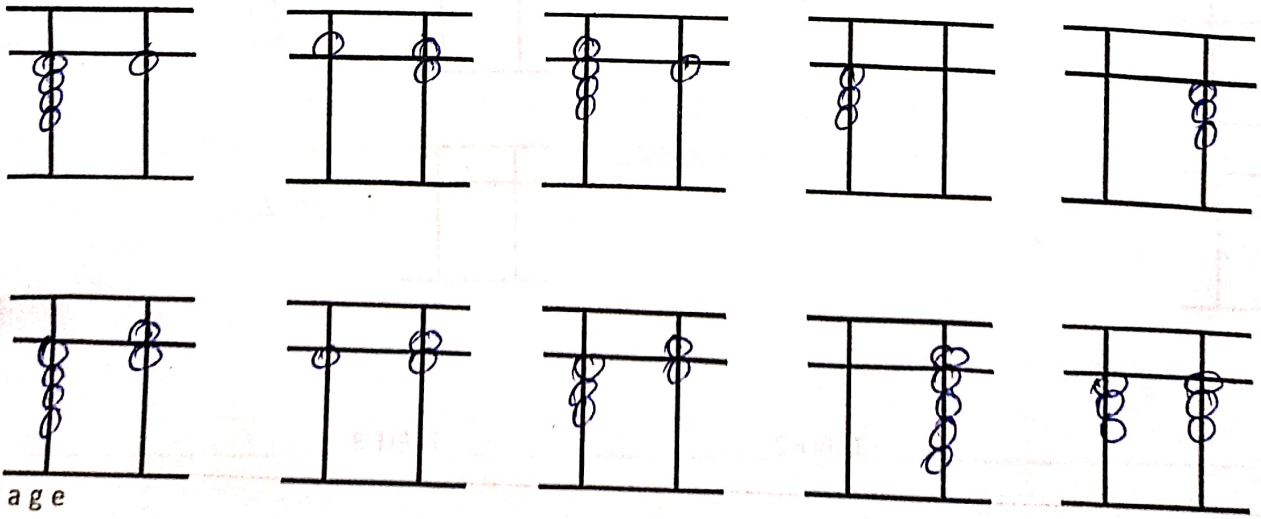

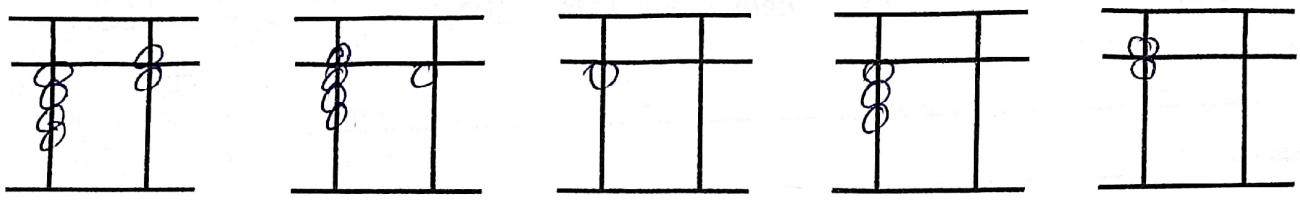

15 X 1 = 15

Addition (On Tool)

10 x 1 = 10

1	2	3	4	5	6	7	8	9	10
9 -7 2	4 -3 7	1 1 5	2 1 5	5 2 -6	8 -7 5	3 6 -4	5 3 -6	9 -5 5	6 -1 3

Match the Following

10 x 1 = 10

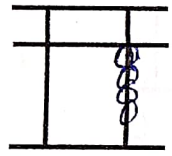

12

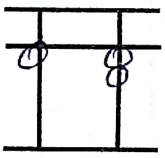

4

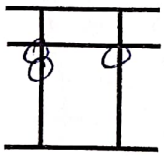

73

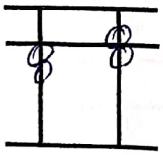

21

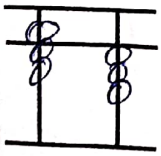

26

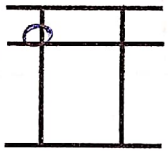

35

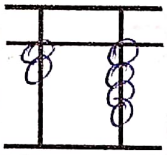

10

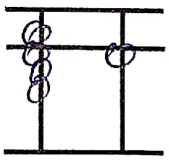

50

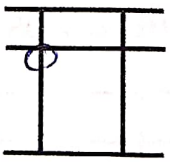

24

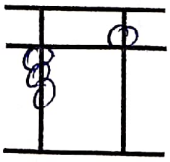

81

TABLE 1 _____ TABLE 2 _____ TABLE 3 _____