PRACTICE SHEET - 14

Org by – ABACUS ACADEMY , KALNA

SENIOR Level

Name : _____

Centre Name : _____

TIME = 5 MIN

FULL MARKS = 50

DRAW THE BEADS :

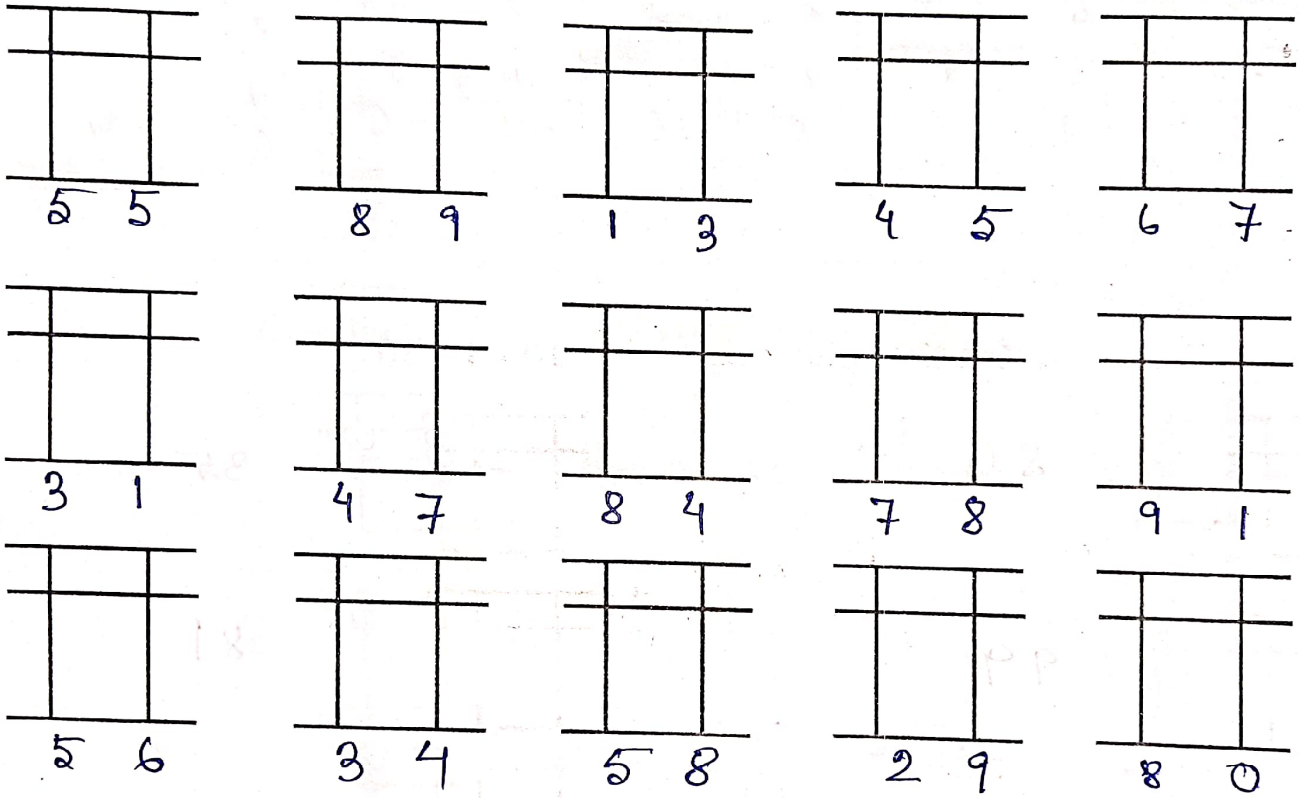

15 X 1 = 15

WRITE THE VALUE OF THE BEADS :

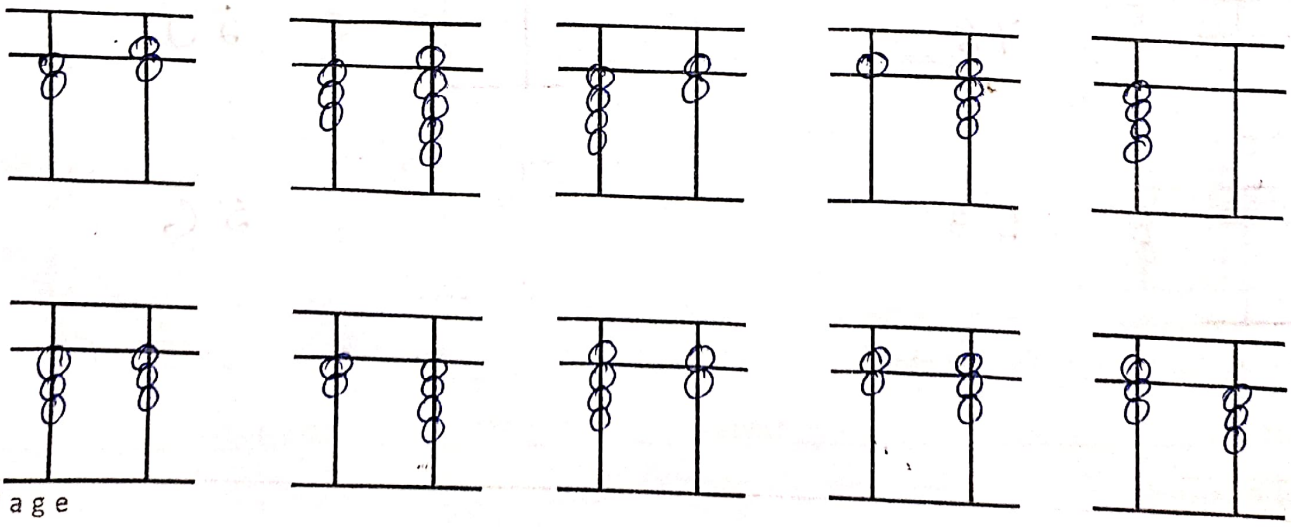

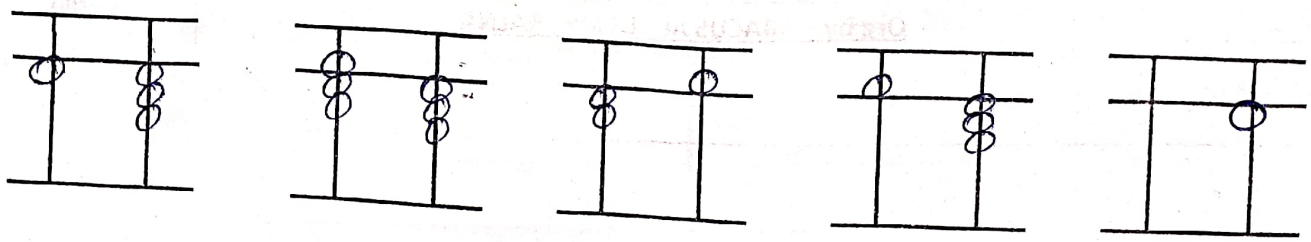

15 X 1 = 15

Addition (On Tool)

10 x 1 = 10

1	2	3	4	5	6	7	8	9	10
9 -7 2	4 5 -7	1 8 -6	5 4 -8	2 6 -5	8 1 -7	3 5 -6	8 -7 6	2 7 -4	6 3 -5

Match the Following

10 x 1 = 10

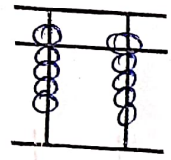

86

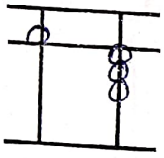

99

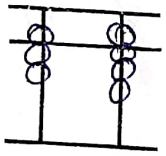

69

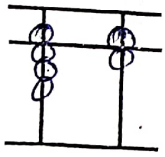

78

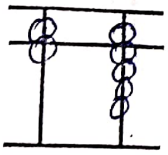

53

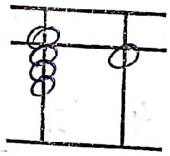

35

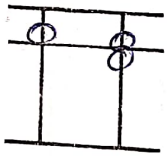

81

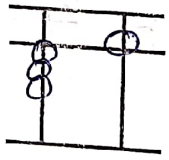

49

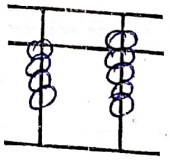

50

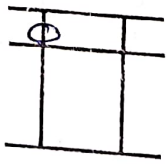

56

TABLE 1 _____ TABLE 2 _____ TABLE 3 _____